**Unit 10: Lesson 8** **Name**_____

**Guided Learning Task 1** (write all the numbers in the spaces)

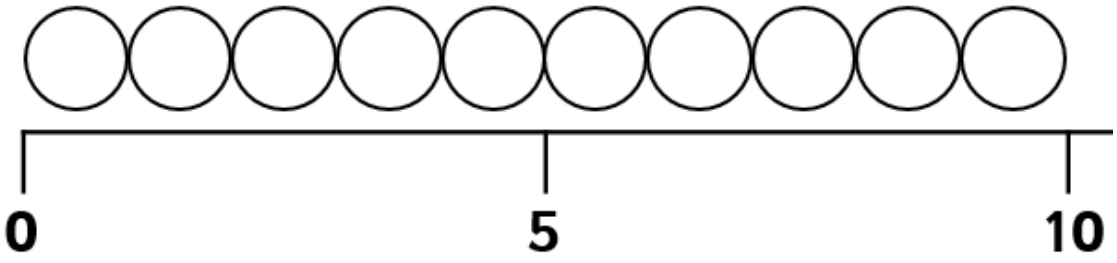


**Guided Learning Task 2** (write the numbers in the spaces)

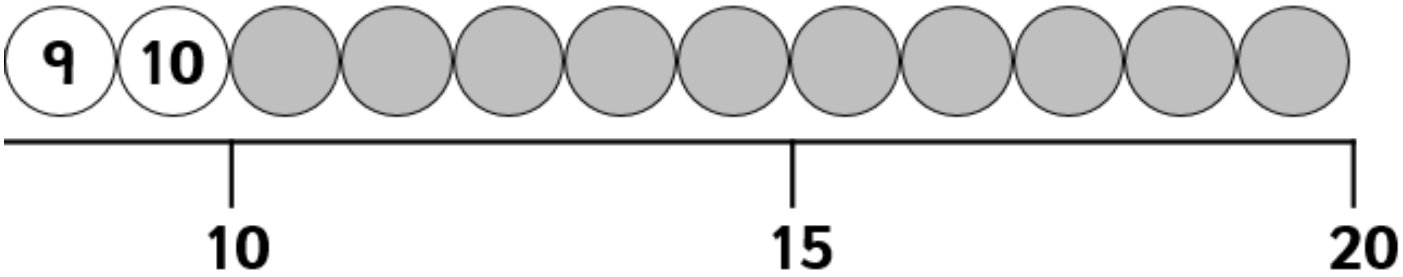

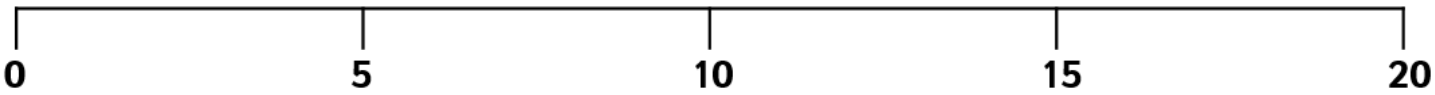

**Guided Learning Task 3** (write the four numbers in the correct spaces)

The numbers are: **6** **16** **14** **3**

© Red Rose Mastery Maths Scheme: Year 1 (2020)

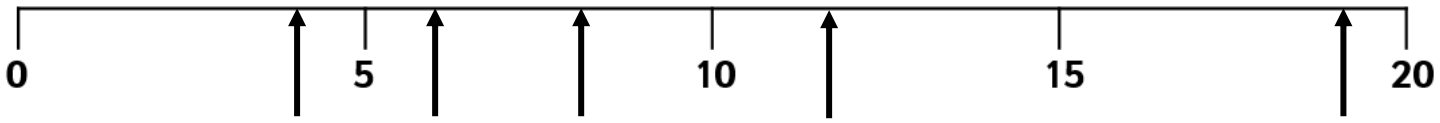

**Independent Learning** (match the number to the arrow on the number line)

| | | | | |
|---|---|---|---|---|
| 6 | 4 | 8 | 19 | 12 |

Write four more numbers on the number line in the correct places.

© Red Rose Mastery Maths Scheme: Year 1 (2020)