Unit 9: Lesson 9 **Name_____**

Guided Learning Task 1

What is the number that the arrow is pointing to?

1.

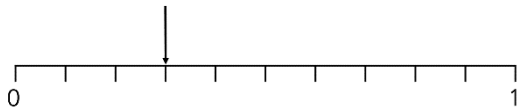

2.

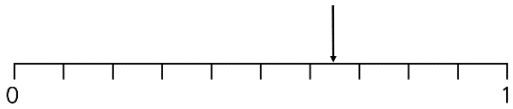

Draw an arrow to show where the given number will be on the number line.

3. **0.22**

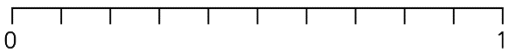

4. **0.79**

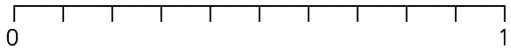

Guided Learning Task 2

What is the number that the arrow is pointing to?

1.

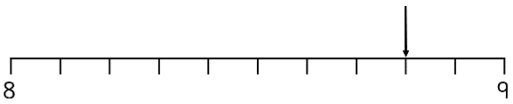

2.

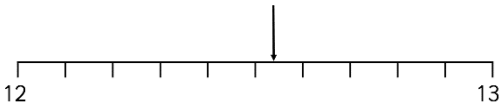

3.

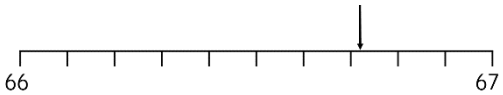

4.

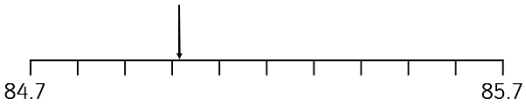

Draw an arrow to show where the given number will be on the number line.

5.

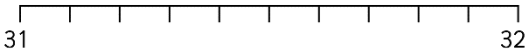

31.47

6.

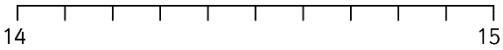

14.81

7.

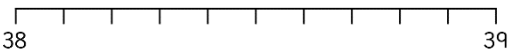

38.08

8.

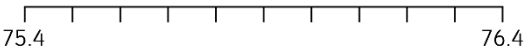

76.15

© Red Rose Mastery Maths Scheme: Year 4 (2021)

Independent Learning Tasks

What is the number that the arrow is pointing to?

1.

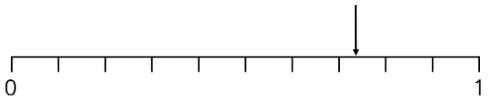

2.

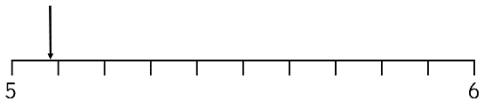

3.

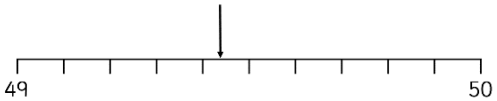

4.

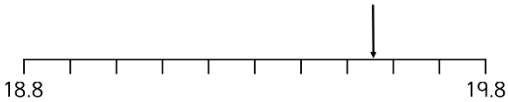

5.

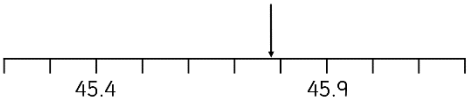

6.

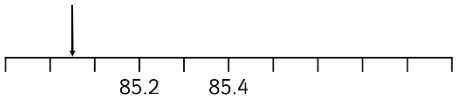

Draw an arrow to show where the given number will be on the number line.

7. **0 .72**

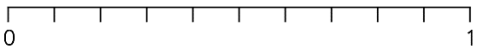

8. **0.91**

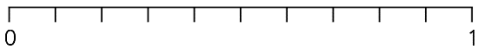

9. **0.46**

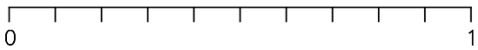

10. **4.39**

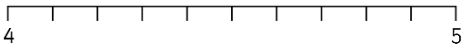

11.

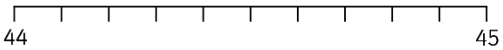

44.34

12.

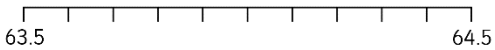

63.88

13.

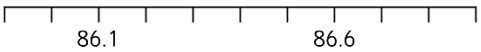

86.42

14.

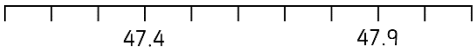

48.05

15. **2.41**

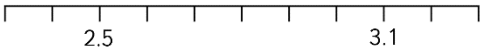

16.

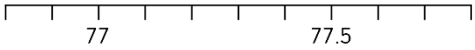

76.87

© Red Rose Mastery Maths Scheme: Year 4 (2021)