Unit 27: Lesson 5 **Name**_____

Guided Learning Task 1 (Use the bar to find the missing number.)

$\frac{1}{6}$ of $\square$ = 5

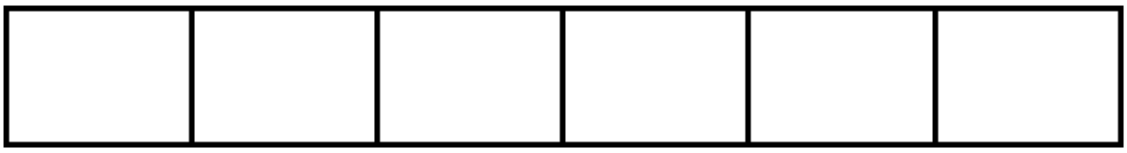

$\frac{1}{9}$ of $\square$ = 8

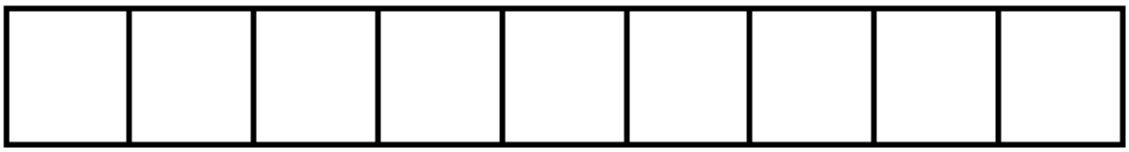

Guided Learning Task 2 (Use the bar to find the missing number.)

$\frac{2}{6}$ of $\square$ = 12

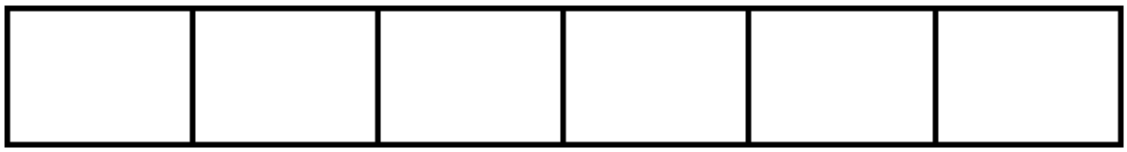

$\frac{3}{9}$ of $\square$ = 15

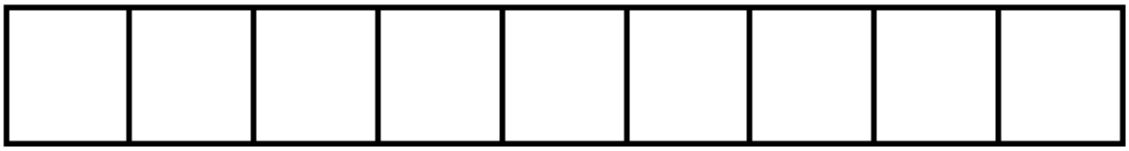

© Red Rose Mastery Maths Scheme: Year 3 (2020)

Independent Learning Tasks

Use the bar to find the missing number.

$\frac{1}{8}$ of $\square$ = 7

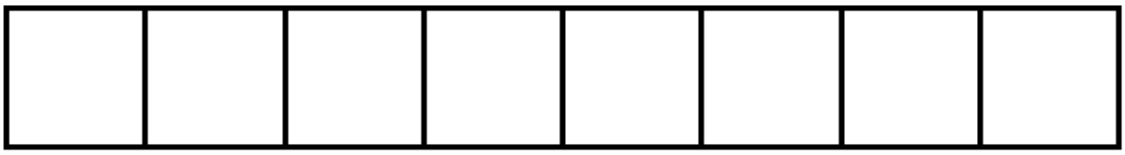

$\frac{1}{7}$ of $\square$ = 8

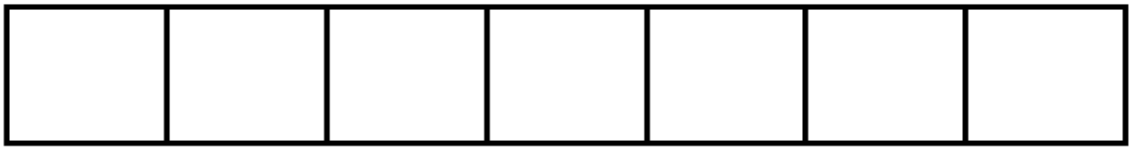

$\frac{4}{6}$ of $\square$ = 36

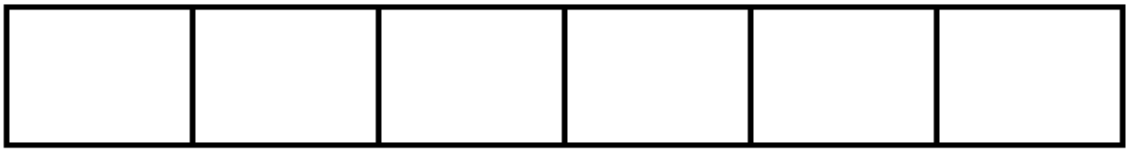

$\frac{5}{9}$ of $\square$ = 30

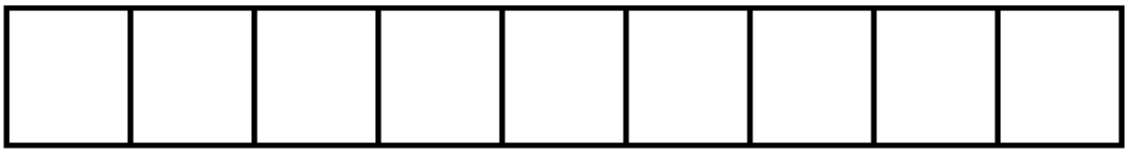

$\frac{9}{12}$ of $\square$ = 99

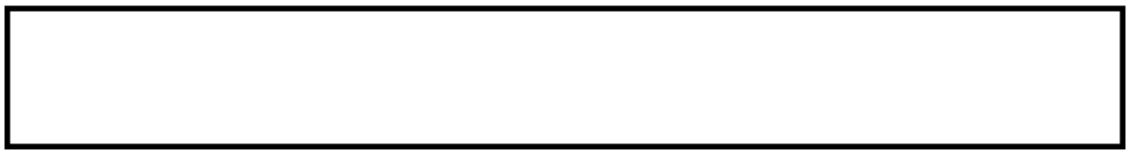

© Red Rose Mastery Maths Scheme: Year 3 (2020)