Five Minutes To the Hour

1. Underneath each clock, write the time shown in words.

a.

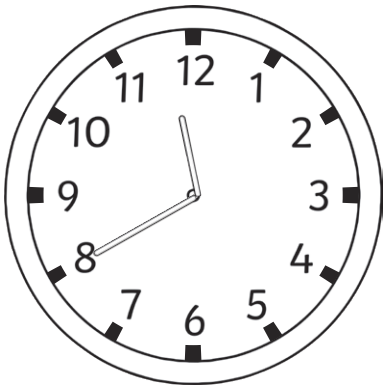

_____ minutes to twelve

b.

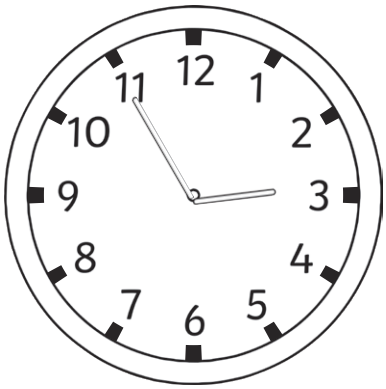

five minutes to _____

c.

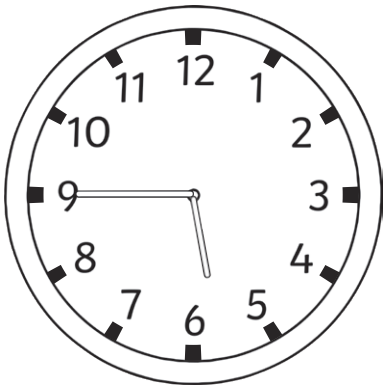

_____ to six

d.

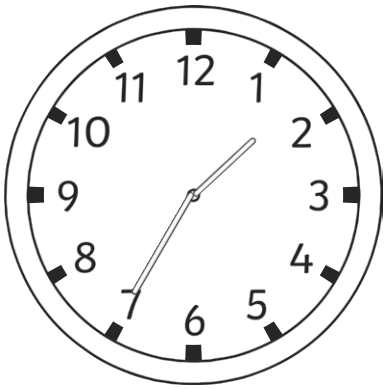

_____ minutes to two

e.

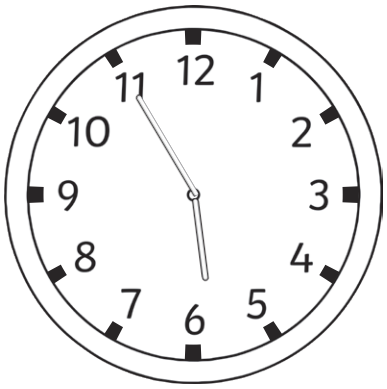

_____ minutes to _____

f.

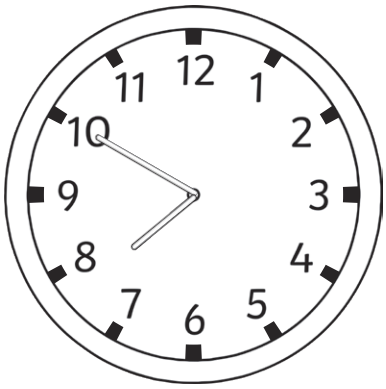

_____ minutes to _____

visit twinkl.com

2. Use a ruler to draw hands on the clock faces to show these times. For some of the questions, the hour hand has been done for you

a.

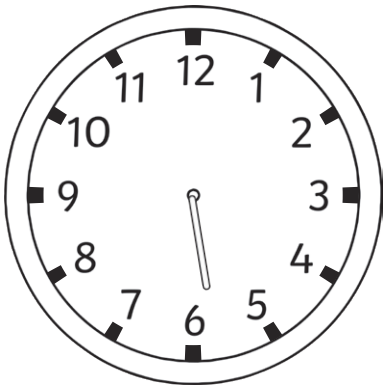

five minutes to six

b.

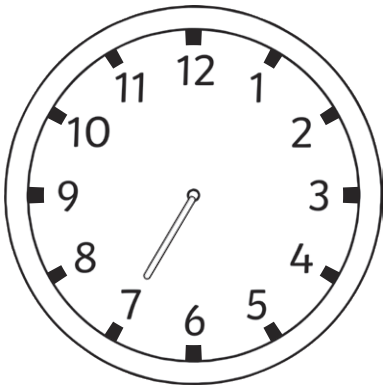

ten minutes to seven

c.

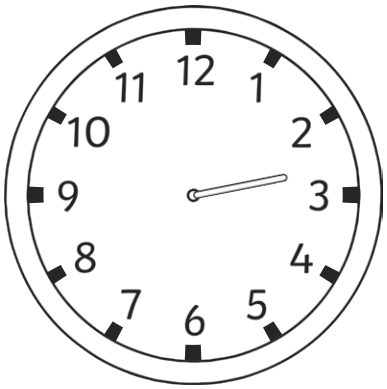

quarter to three

d.

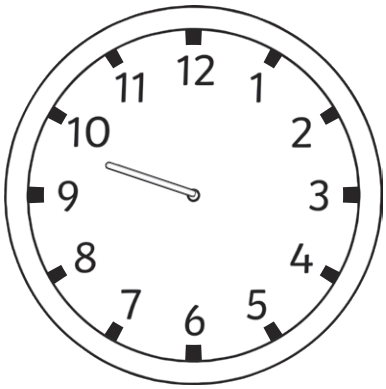

twenty minutes to ten

e.

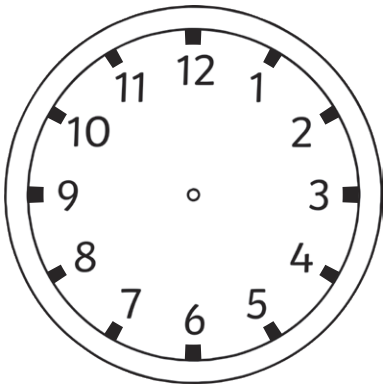

twenty-five minutes to two

f.

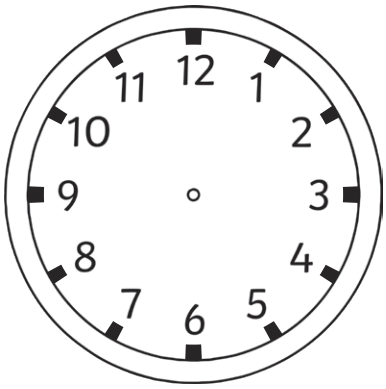

five minutes to twelve

visit twinkl.com

Five Minutes To the Hour

1. Underneath each clock, write the time shown in words.

a.

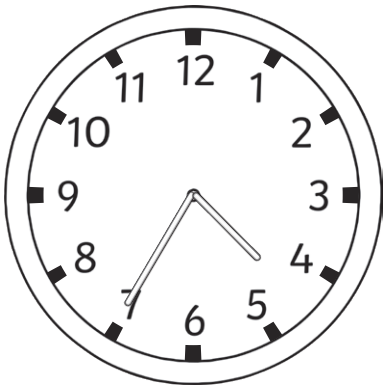

_____ minutes to _____

b.

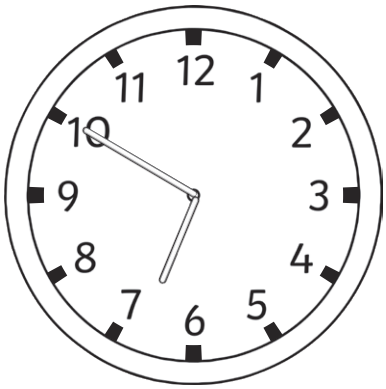

_____ minutes to _____

c.

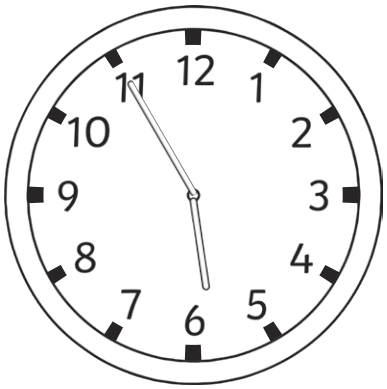

_____ minutes to _____

d.

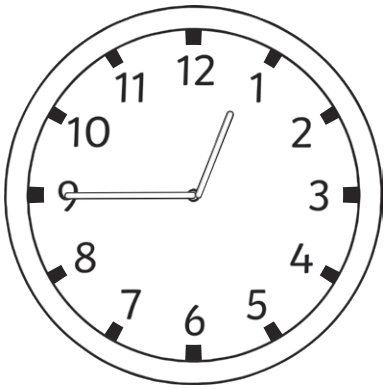

_____to _____

e.

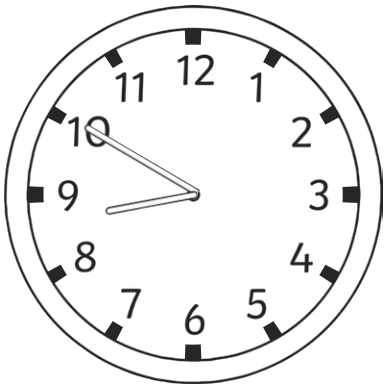

_____ minutes to _____

f.

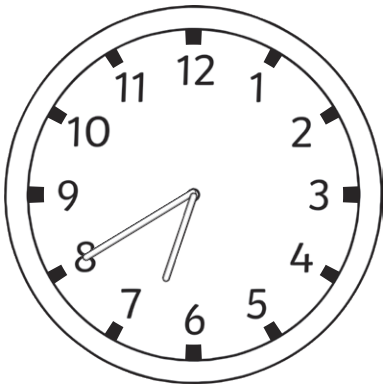

_____ minutes to _____

visit twinkl.com

2. Use a ruler to draw hands on the clock faces to show these times.

a.

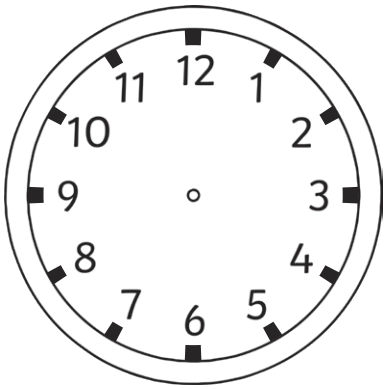

quarter to six

b.

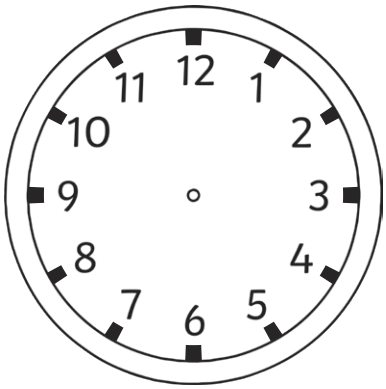

five minutes to four

c.

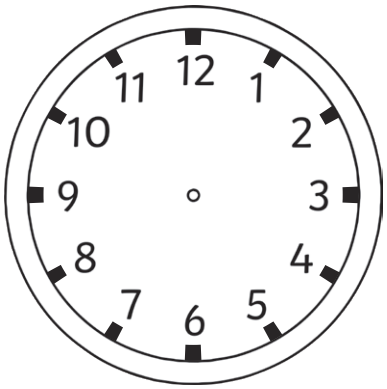

five minutes to two

d.

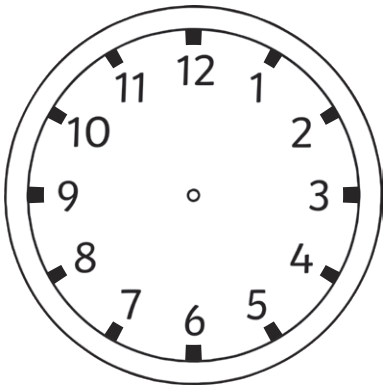

twenty minutes to seven

e.

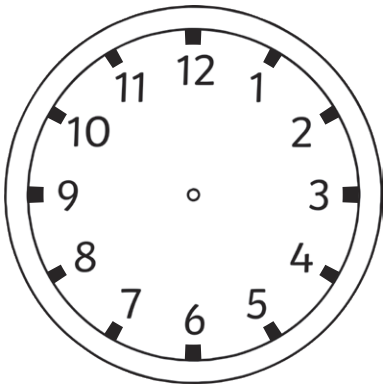

ten minutes to three

f.

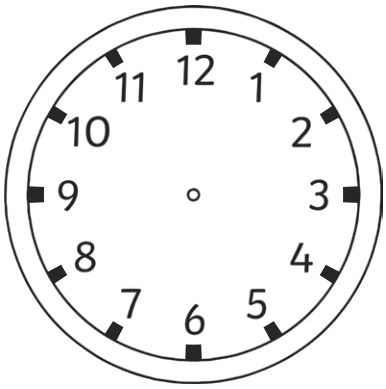

twenty-five minutes to eleven

visit twinkl.com

Five Minutes To the Hour

1. Underneath each clock, write the time shown in words.

a.

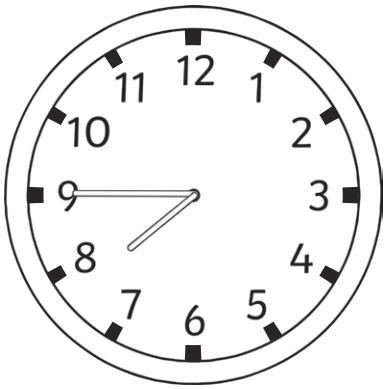

_____

b.

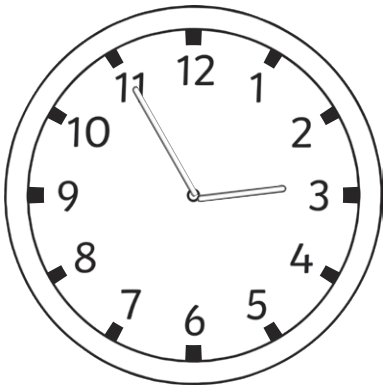

_____

c.

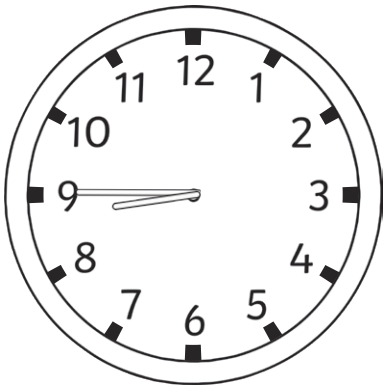

_____

d.

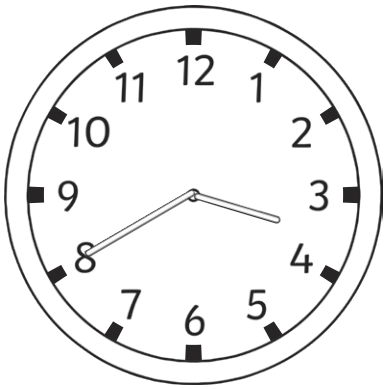

_____

e.

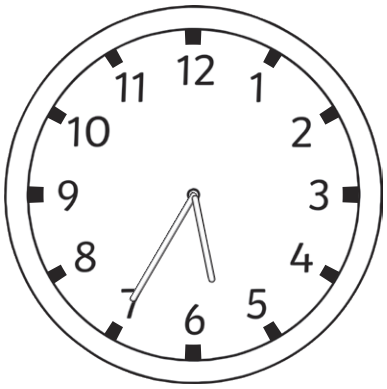

_____

f.

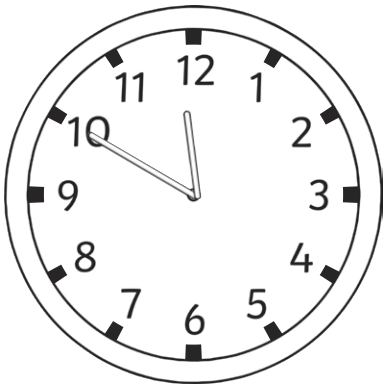

_____

visit twinkl.com

2. Use a ruler to draw hands on the clock faces to show these times.

a.

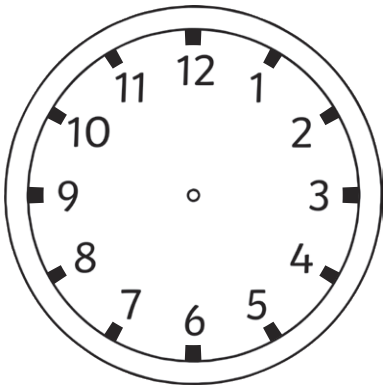

twenty-five minutes to twelve

b.

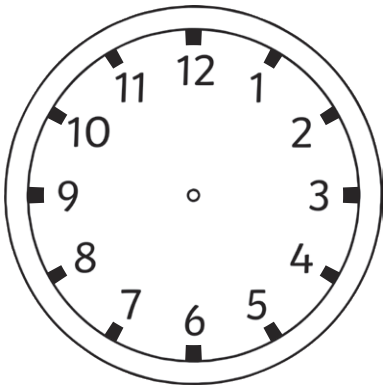

twenty minutes to two

c.

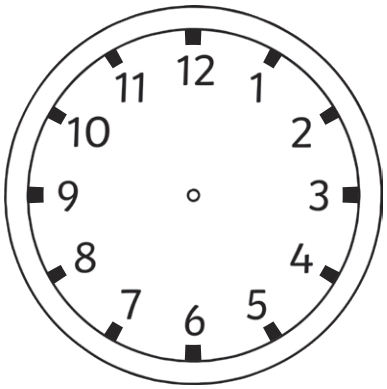

quarter to six

d.

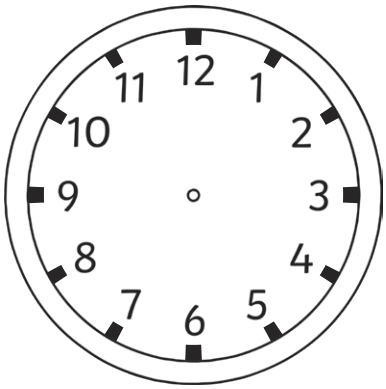

ten minutes to three

e.

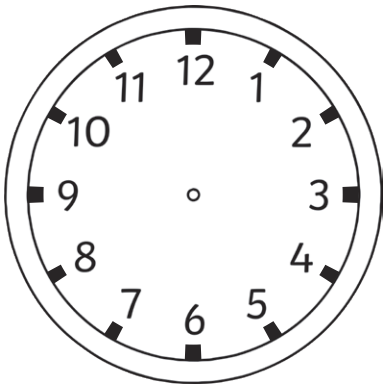

twenty minutes to ten

f.

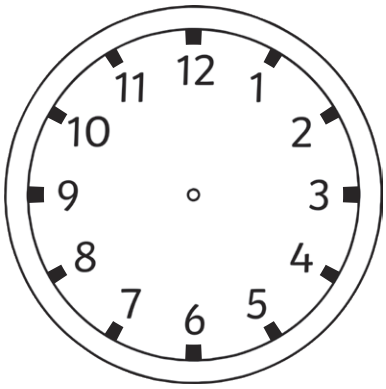

five minutes to eleven

visit twinkl.com

Answers

1. Underneath each clock, write the time shown in words.

a.

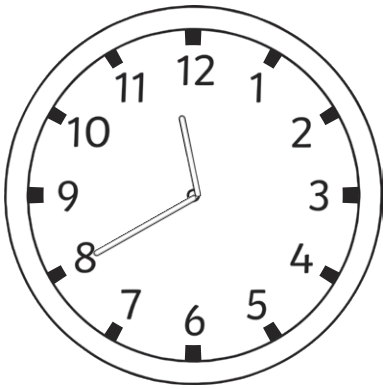

twenty minutes to twelve

b.

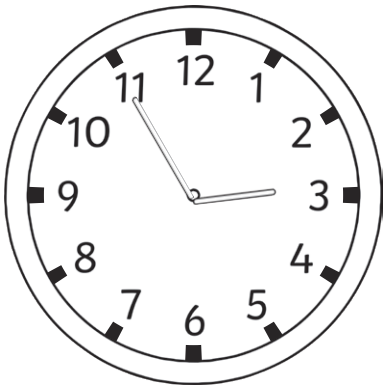

five minutes to **three**

c.

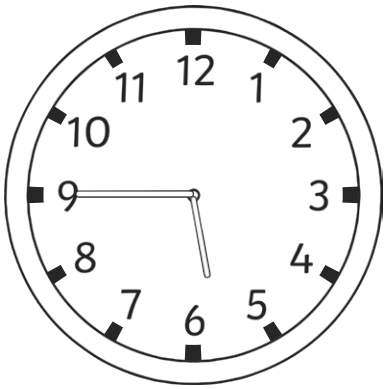

quarter to six

d.

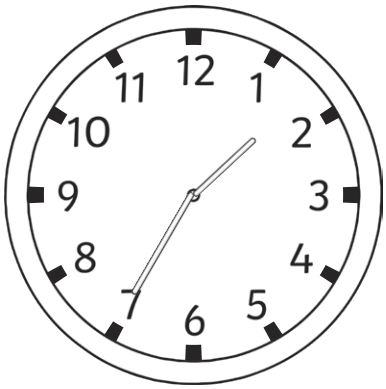

twenty-five minutes to two

e.

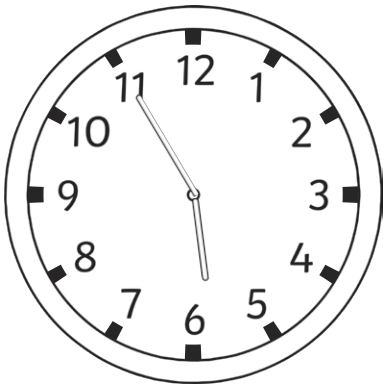

five minutes to **four**

f.

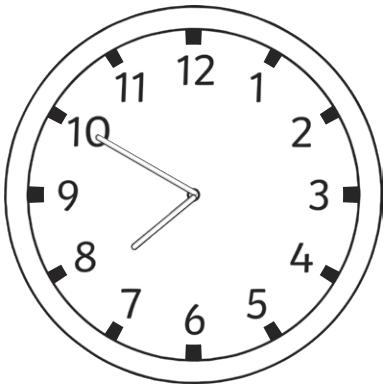

ten minutes to **eight**

visit twinkl.com

Answers

2. Use a ruler to draw hands on the clock faces to show these times. For some of the questions, the hour hand has been done for you

a.

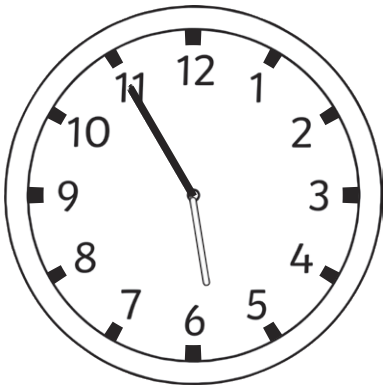

five minutes to six

b.

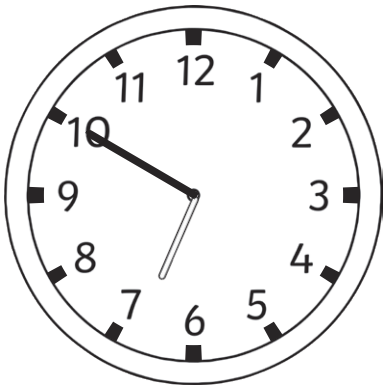

ten minutes to seven

c.

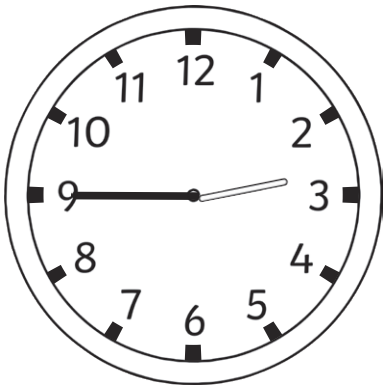

quarter to three

d.

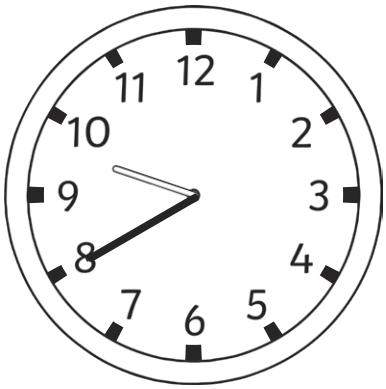

twenty minutes to ten

e.

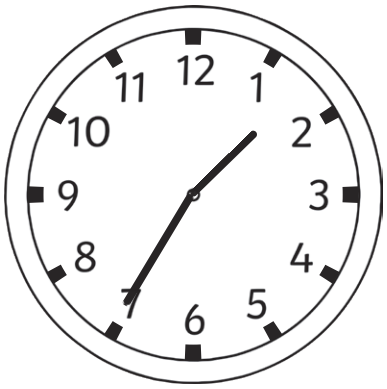

twenty-five minutes to two

f.

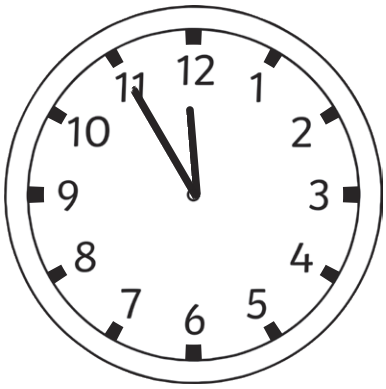

five minutes to twelve

visit twinkl.com

Answers

1. Underneath each clock, write the time shown in words.

a.

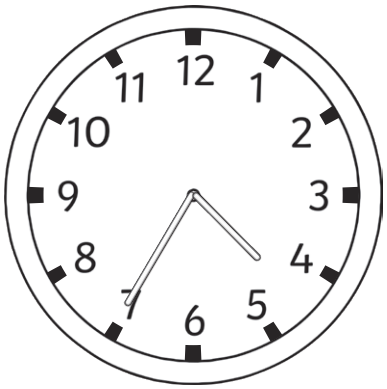

twenty-five minutes to **five**

b.

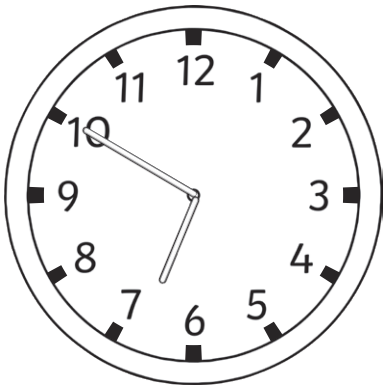

ten minutes to **seven**

c.

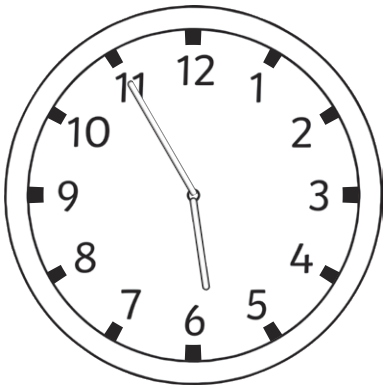

five minutes to **six**

d.

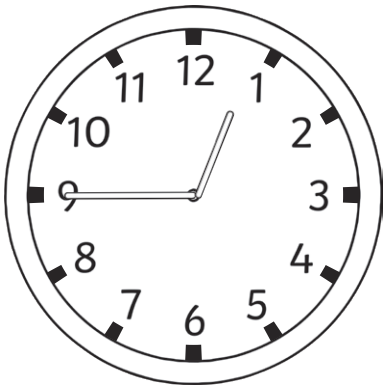

quarter to **one**

e.

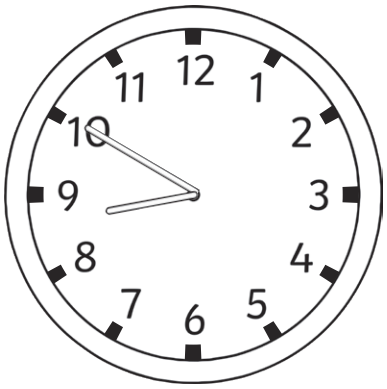

ten minutes to **nine**

f.

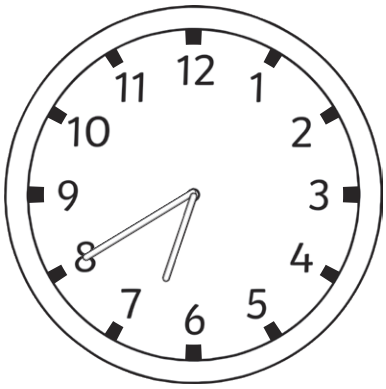

twenty minutes to **seven**

visit twinkl.com

Answers

2. Use a ruler to draw hands on the clock faces to show these times.

a.

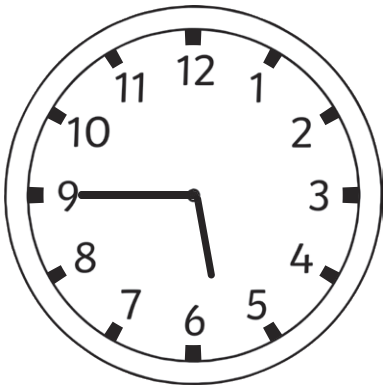

quarter to six

b.

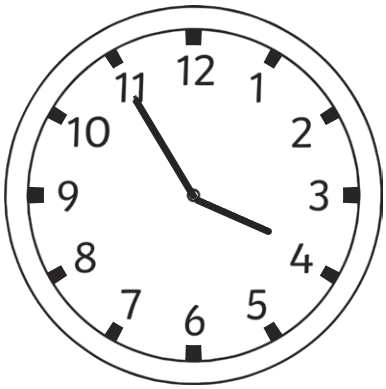

five minutes to four

c.

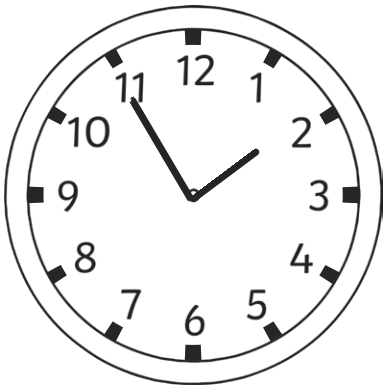

five minutes to two

d.

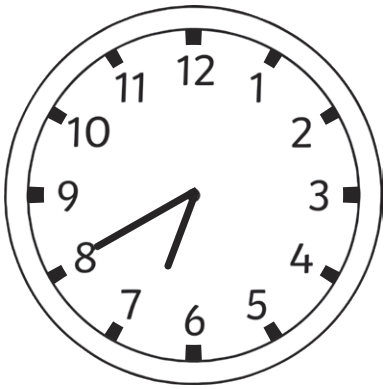

twenty minutes to seven

e.

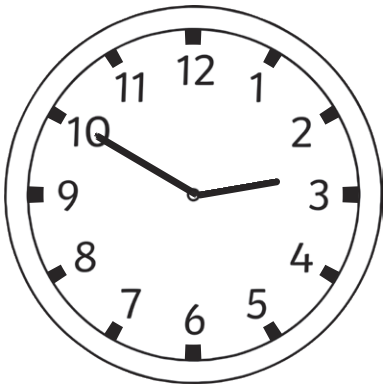

ten minutes to three

f.

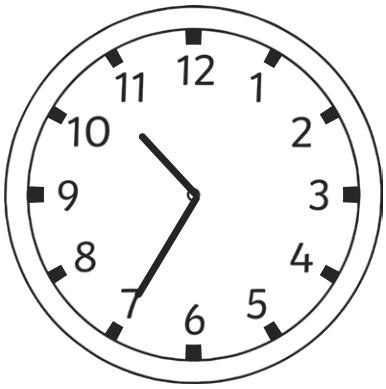

twenty-five minutes to eleven

visit twinkl.com

Answers

1. Underneath each clock, write the time shown in words.

a.

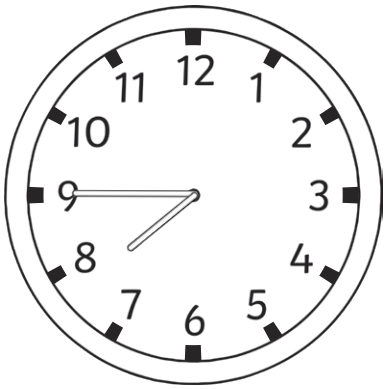

quarter to eight

b.

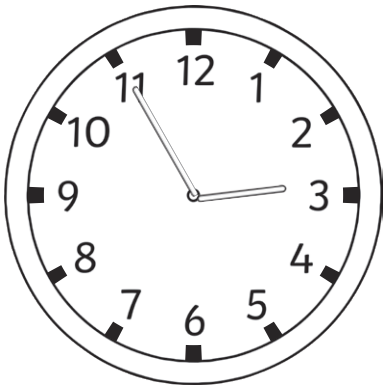

five minutes to three

c.

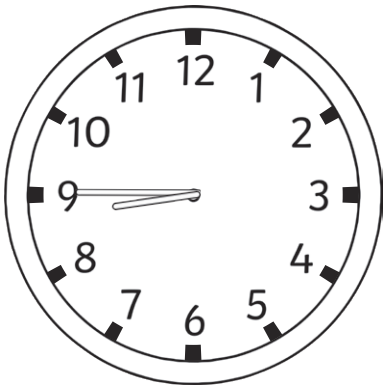

quarter to nine

d.

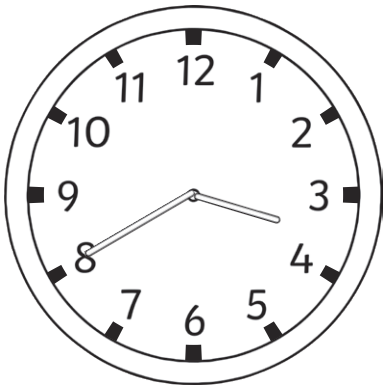

twenty minutes to four

e.

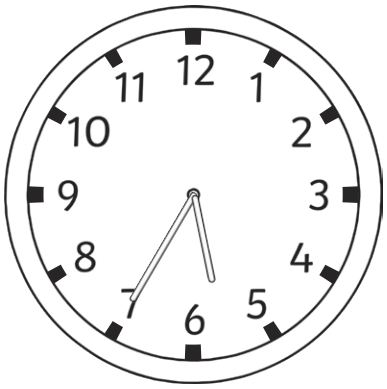

twenty-five minutes to six

f.

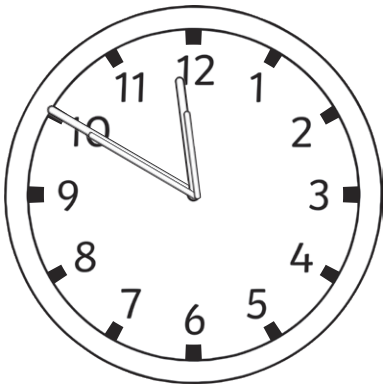

ten minutes to twelve

visit twinkl.com

Answers

2. Use a ruler to draw hands on the clock faces to show these times.

a.

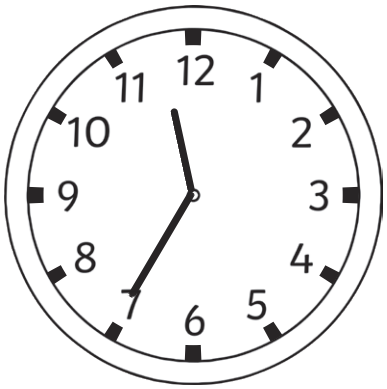

twenty-five minutes to twelve

b.

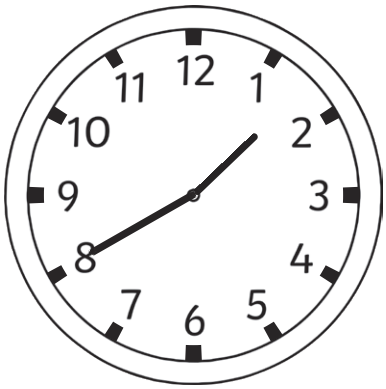

twenty minutes to two

c.

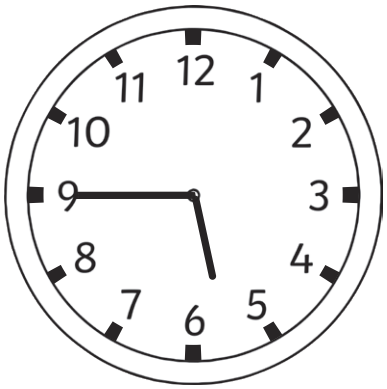

quarter to six

d.

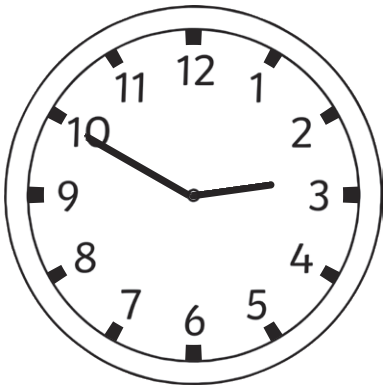

ten minutes to three

e.

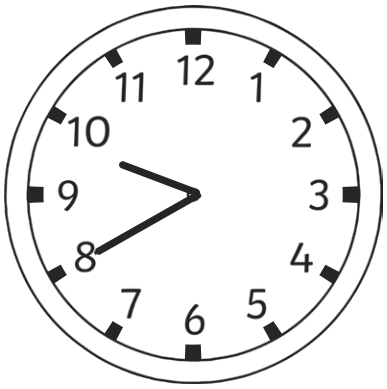

twenty minutes to ten

f.

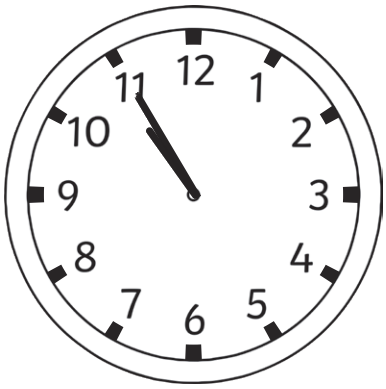

five minutes to eleven

visit twinkl.com