Unit 10: Lesson 3 **Name**_____

Guided Learning Task 1 (write **most** and **fewest** in the correct places)

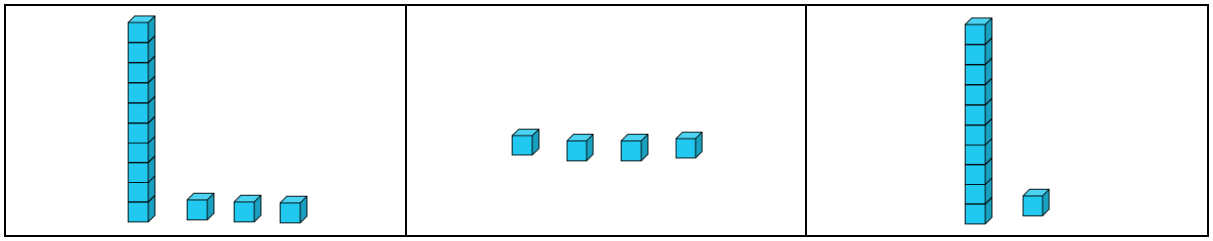

_____ _____ _____

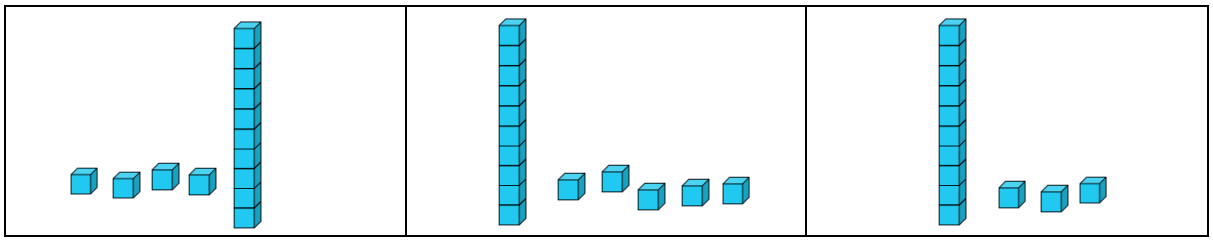

_____ _____ _____

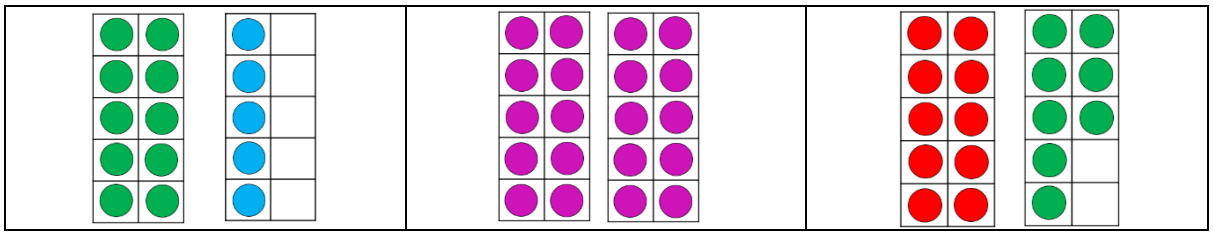

Guided Learning Task 2 (write **most** and **fewest** in the correct places)

_____ _____ _____

© Red Rose Mastery Maths Scheme: Year 1 (2020)

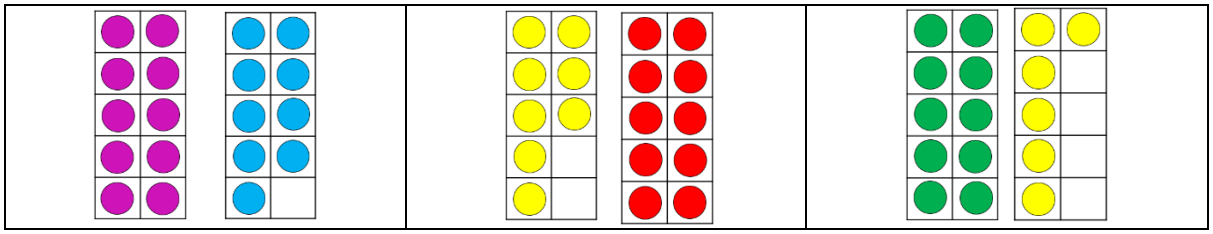

Independent Learning (write **most** and **fewest** in the correct places)

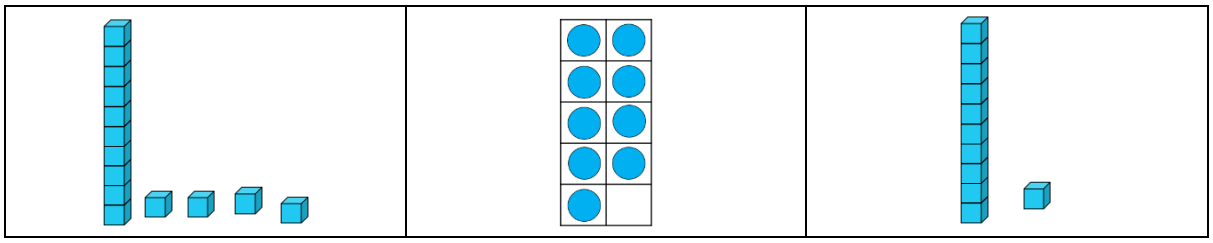

Make these numbers then write **most** and **least** in the correct places.

13	**19**	**14**

2	**12**	**20**

© Red Rose Mastery Maths Scheme: Year 1 (2020)